General Certificate of Education
Advanced Level Examination
June 2012

Classical Civilisation CIV3A

Unit 3A Mycenaean Civilisation

Tuesday 29 May 2012 9.00 am to 10.30 am

For this paper you must have:
- an AQA 12-page answer book.

Time allowed
- 1 hour 30 minutes

Instructions
- Use black ink or black ball-point pen. Do **not** use pencil or gel pen.
- Write the information required on the front of your answer book.
  The **Paper Reference** is CIV3A.
- Answer questions from **two** options.
  Choose **one** option from Section 1 and **one** option from Section 2.
  Answer **all** questions from the options you have chosen.
- Do all rough work in your answer book. Cross through any work that you do not want to be marked.
  Do **not** tear out any part of the book. All work must be handed in.
- If you use more than one book, check that you have written the information required on each book.

Information
- The marks for questions are shown in brackets.
- The maximum mark for this paper is 75.
- You will be marked on your ability to:
  – use good English
  – organise information clearly
  – use specialist vocabulary where appropriate.

Section 1

Choose **either** Option A **or** Option B.

Answer **all** questions from the option you have chosen.

You may use drawings and diagrams in your answers.

EITHER

Option A

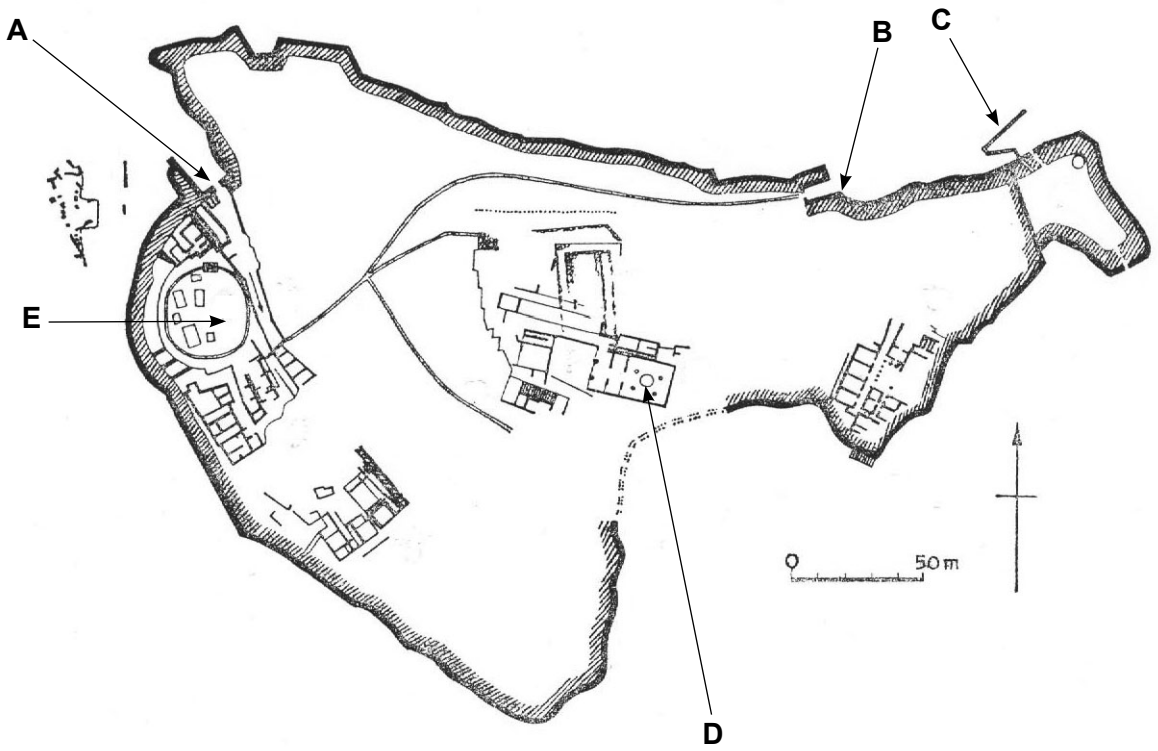

Study the plan of Mycenae below and answer Questions 01 to 03 which follow.

0 1 Identify the features marked **A**, **B**, **C**, **D** and **E**. *(5 marks)*

0 2 How important a contribution do these **five** features make to our understanding of the function of the site? *(10 marks)*

0 3 How important for our understanding of Mycenae is the evidence provided by Tiryns and Pylos? *(20 marks)*

OR

Option B

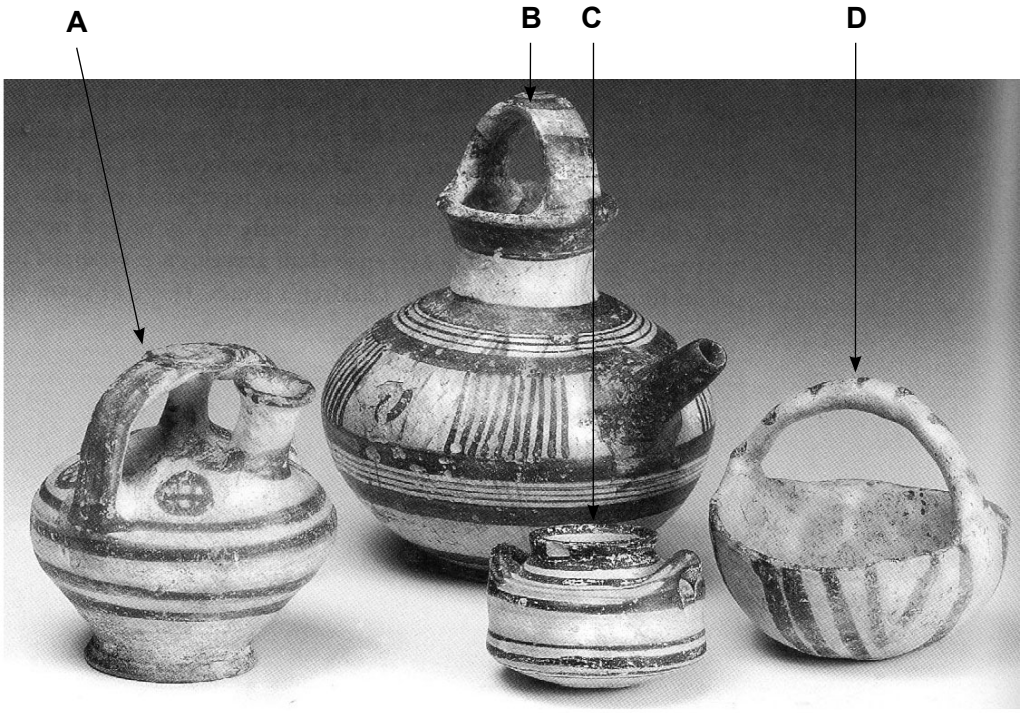

Study the objects in the photograph below and answer Questions 04 to 06 which follow.

0 4 How can pottery help to establish the chronology of a Mycenaean site? Make **five** points. *(5 marks)*

0 5 How far is it possible to determine the uses of each of the pots labelled **A**, **B**, **C** and **D** in the photograph? Give your reasons. *(10 marks)*

0 6 How important is pottery as evidence for the lifestyle of the Mycenaeans? Use specific examples in your answer. *(20 marks)*

Turn over for the next question

Section 2

Choose **either** Option C **or** Option D and answer the question below.

You may use drawings and diagrams in your answer.

EITHER

Option C

0 7 How far do you think that the Linear B tablets give us an incomplete and even misleading picture of Mycenaean society? *(40 marks)*

OR

Option D

0 8 How valuable are the Shaft Graves and their contents as evidence for the nature and variety of Mycenaean art? *(40 marks)*

END OF QUESTIONS

ACKNOWLEDGEMENT OF COPYRIGHT-HOLDERS AND PUBLISHERS

Permission to reproduce all copyright material has been applied for. In some cases, efforts to contact copyright-holders have been unsuccessful and AQA will be happy to rectify any omissions of acknowledgements in future papers if notified.

Option B photograph © Trustees of the British Museum

Copyright © 2012 AQA and its licensors. All rights reserved.